# Géométrie

CM1

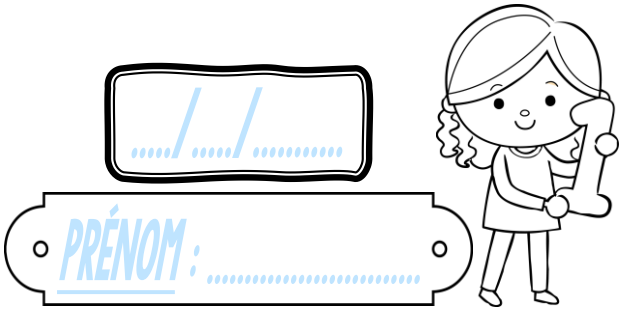


①

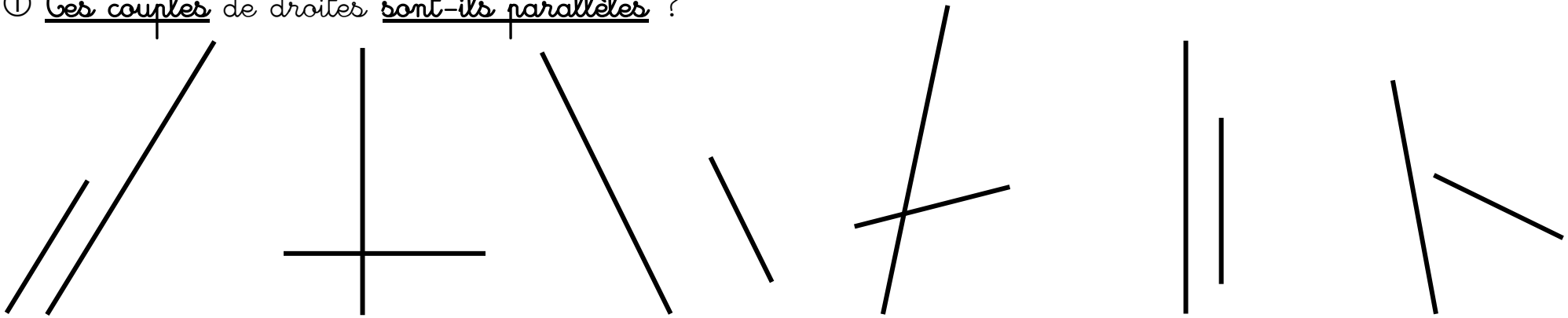

Ces couples de droites sont-ils parallèles ?

Oui Non | Oui Non | Oui Non | Oui Non | Oui Non | Oui Non

② Repasse de la même couleur les côtés parallèles entre eux.

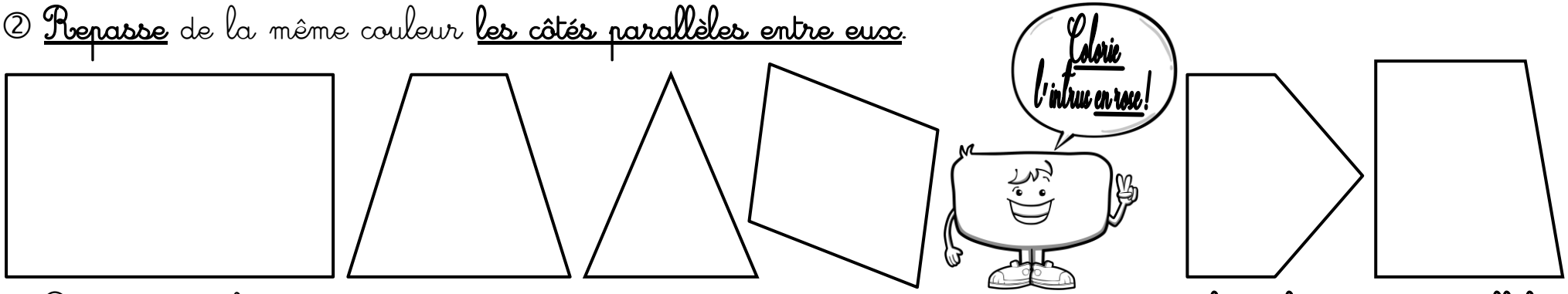


③ Dans ton cahier, trace un carré de 6 carreaux de côté, puis repasse en couleur les côtés parallèles entre eux.

# Géométrie

CM1

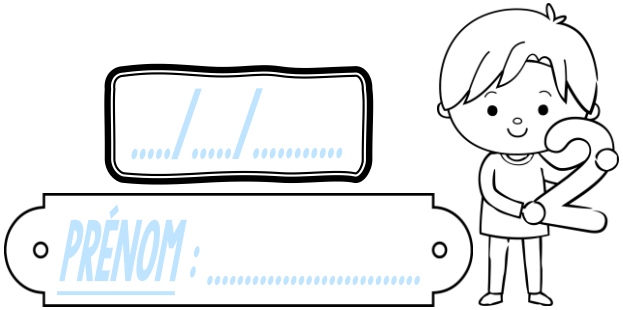


①

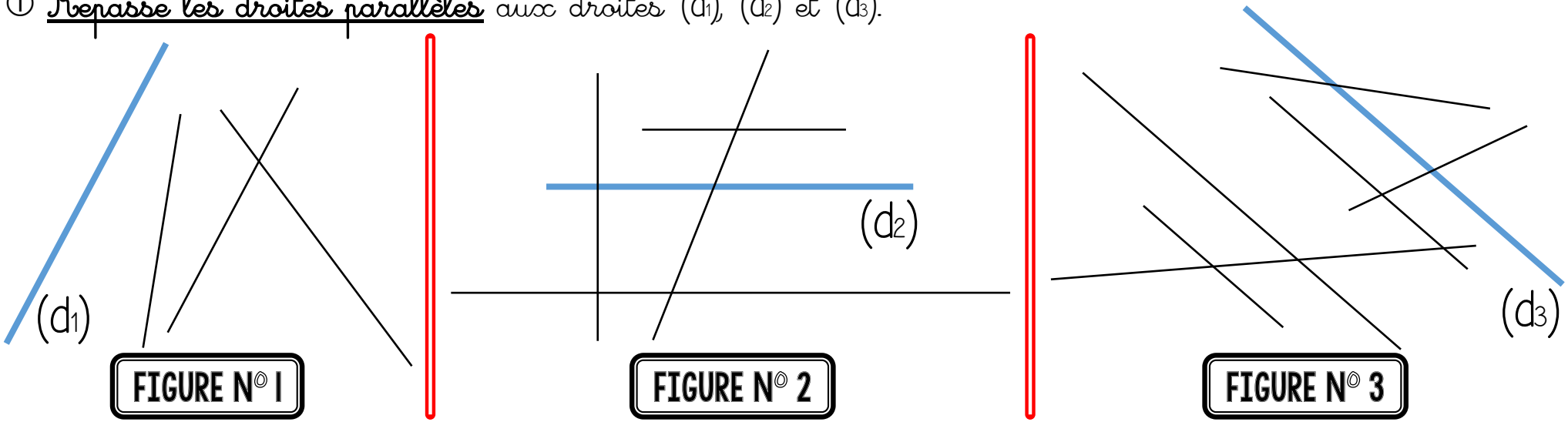

**Repasse les droites parallèles** aux droites ($d_1$), ($d_2$) et ($d_3$).

②

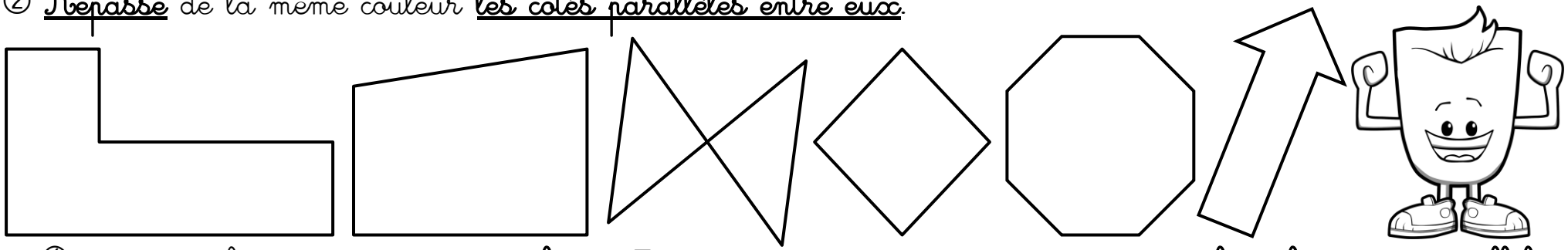

**Repasse** de la même couleur **les côtés parallèles entre eux**.

③ Dans ton cahier, **trace un rectangle** de 5 carreaux sur 8, puis **repasse en couleur les côtés parallèles entre eux**.

# Géométrie

CM1

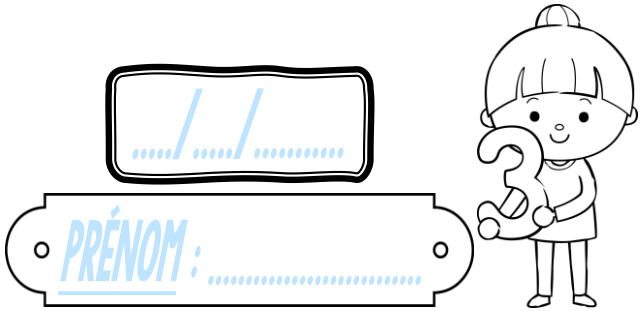


① Repasse les droites parallèles aux droites ($d_1$), ($d_2$) et ($d_3$).

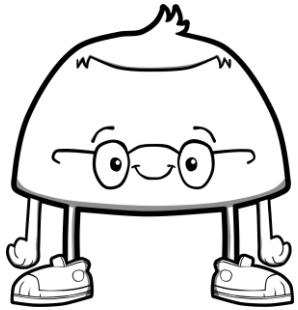

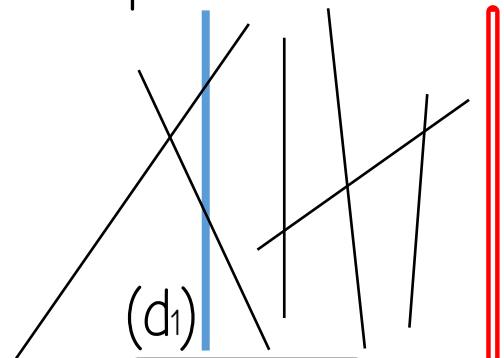


FIGURE N° 1

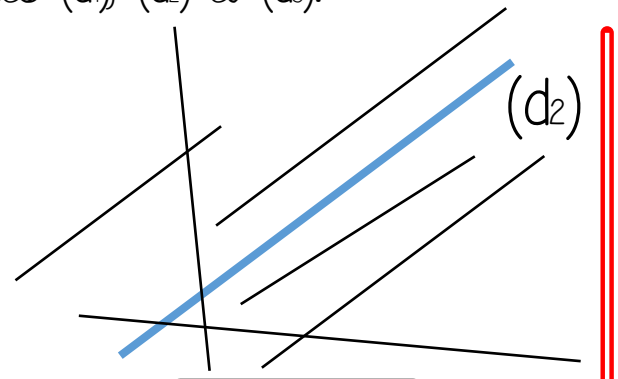


FIGURE N° 2

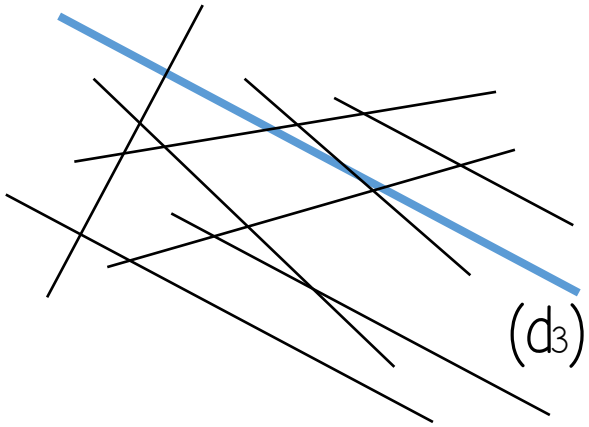


FIGURE N° 3

②

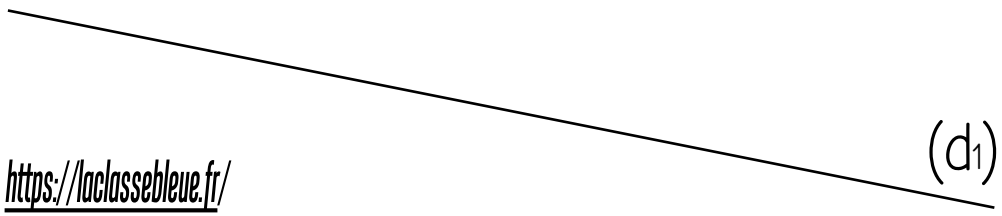

Trace une droite ($d_2$) parallèle à ($d_1$) et distante de 3 cm.

③

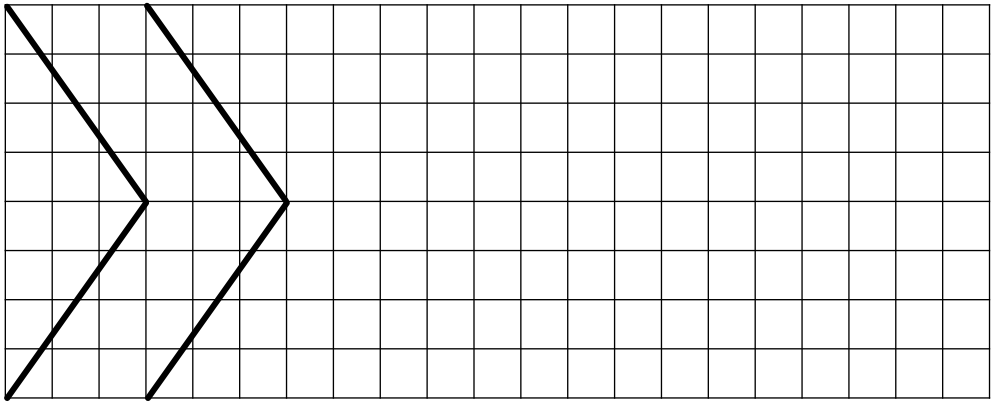

Continue la frise.

# Géométrie

CM1

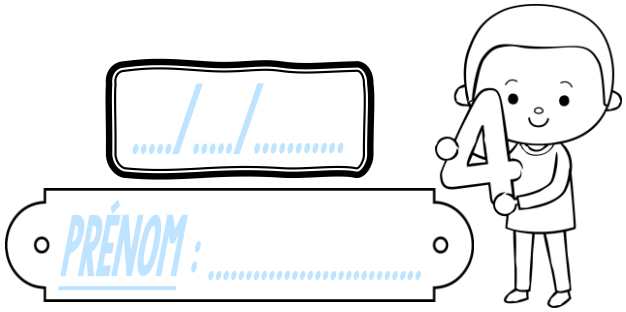


① Repasse les droites parallèles aux droites ($d_1$), ($d_2$) et ($d_3$).

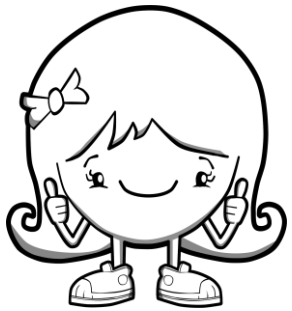

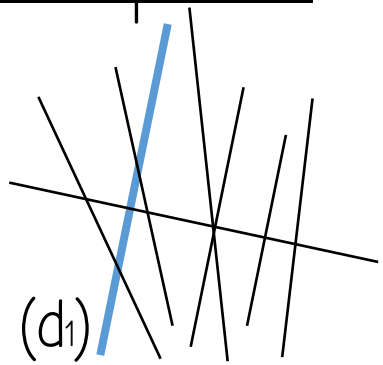


FIGURE N° 1

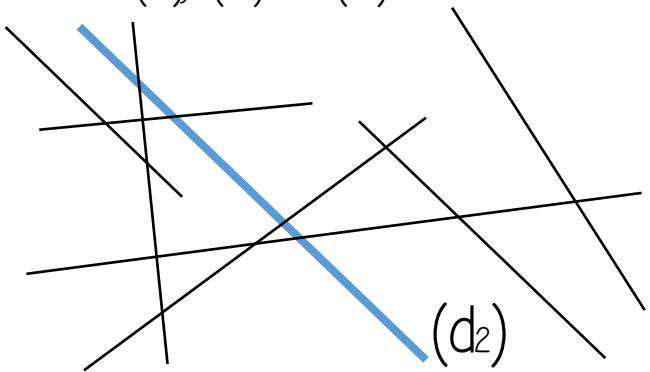


FIGURE N° 2

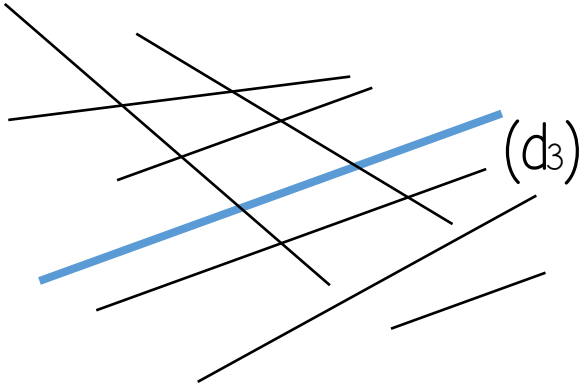


FIGURE N° 3

②

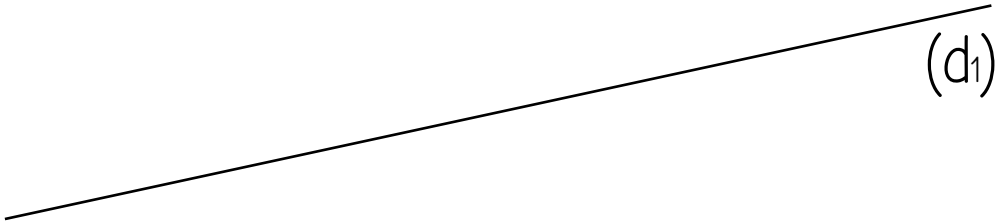

Trace une droite ($d_2$) parallèle à ($d_1$) et distante de 2 cm.

③

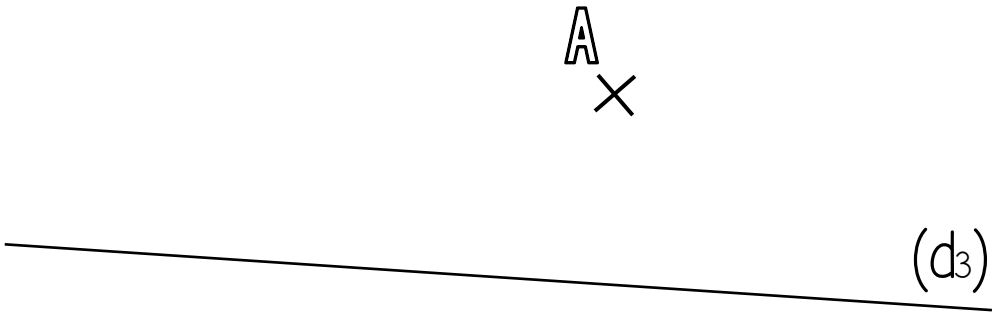

Trace une droite ($d_4$) parallèle à ($d_3$) et passant par le point A.

# Géométrie

CM1

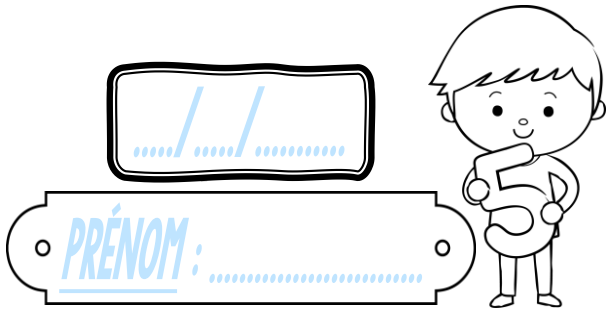


①

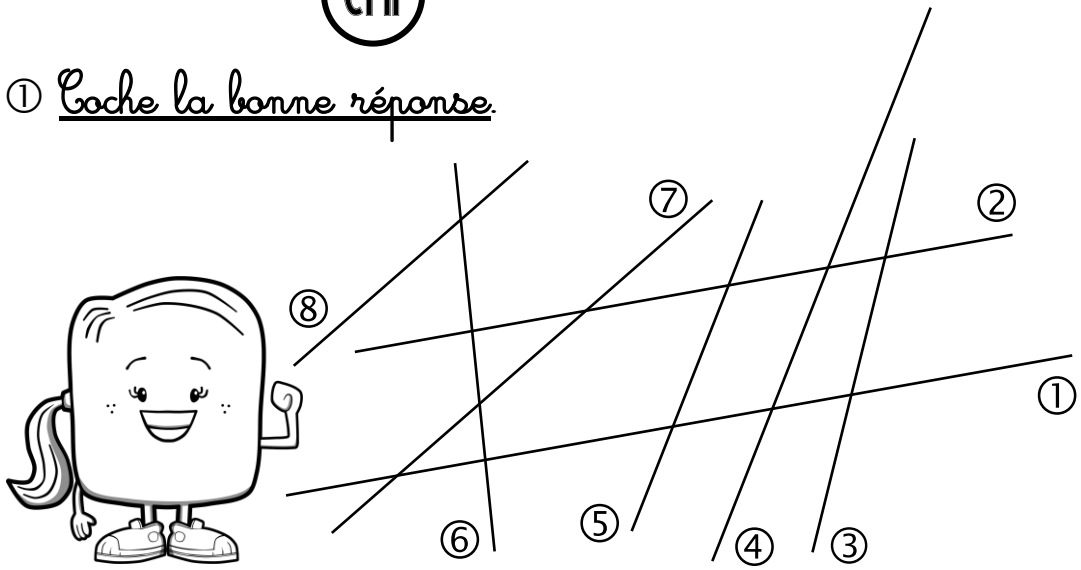

Coche la bonne réponse.

| | |
|---|---|
| 1) Les droites ① et ② sont parallèles. | ❍ Vrai ❍ Faux |
| 2) Les droites ③ et ④ ne sont pas parallèles. | ❍ Vrai ❍ Faux |
| 3) Les droites ③ et ⑤ sont parallèles. | ❍ Vrai ❍ Faux |
| 4) Les droites ⑥ et ⑧ ne sont pas parallèles. | ❍ Vrai ❍ Faux |
| 5) Les droites ⑦ et ⑧ ne sont pas parallèles. | ❍ Vrai ❍ Faux |
| 6) Les droites ④ et ⑤ sont parallèles. | ❍ Vrai ❍ Faux |

②

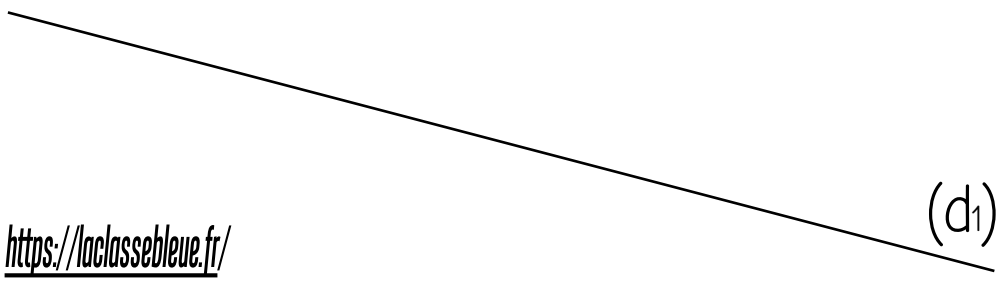

Trace une droite ($d_2$) parallèle à ($d_1$) et distante de 4 cm.

③

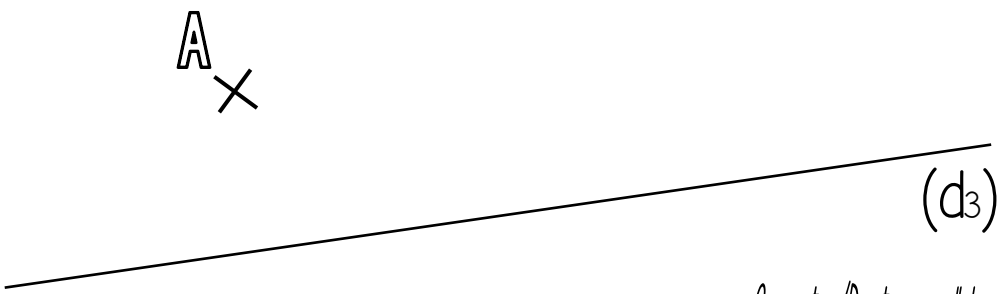

Trace une droite ($d_4$) parallèle à ($d_3$) et passant par le point A.

# Géométrie

CM1

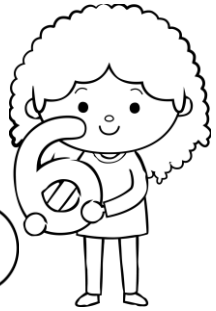

..../..../.....

PRÉNOM : .....

① Repasse les droites parallèles aux droites ($d_1$), ($d_2$) et ($d_3$).

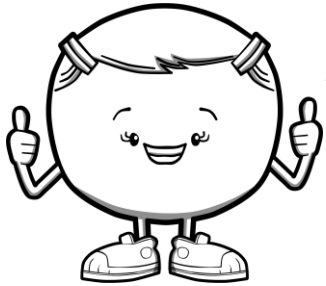

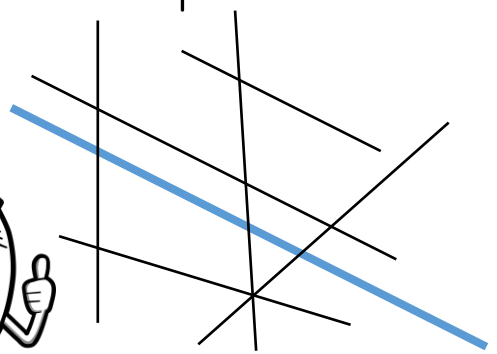


FIGURE N° 1

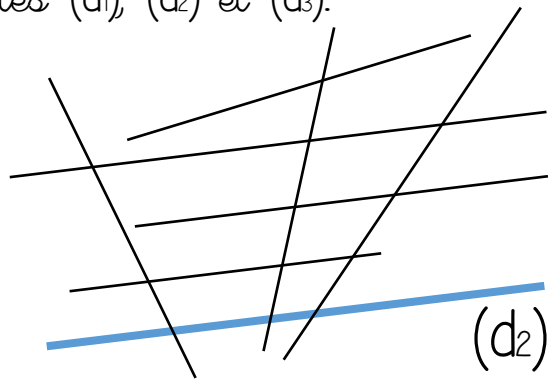


FIGURE N° 2

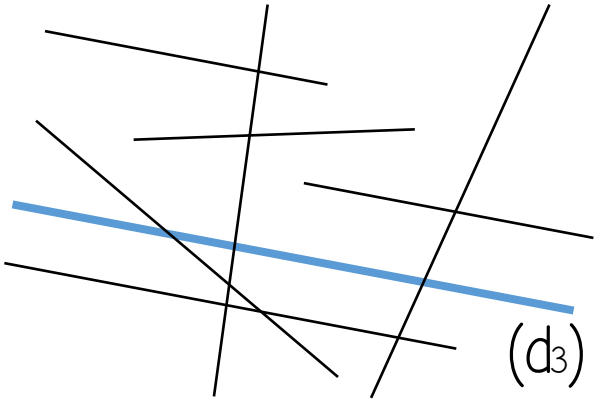


FIGURE N° 3

②

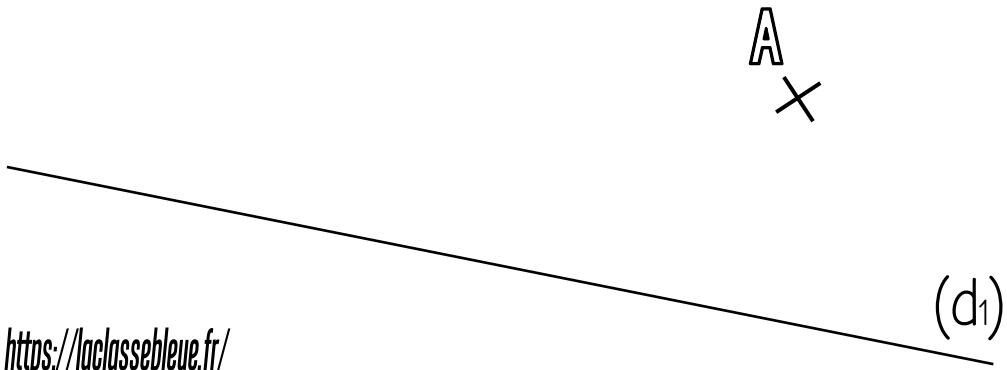

Trace une droite ($d_2$) parallèle à ($d_1$) et passant par le point A.

③

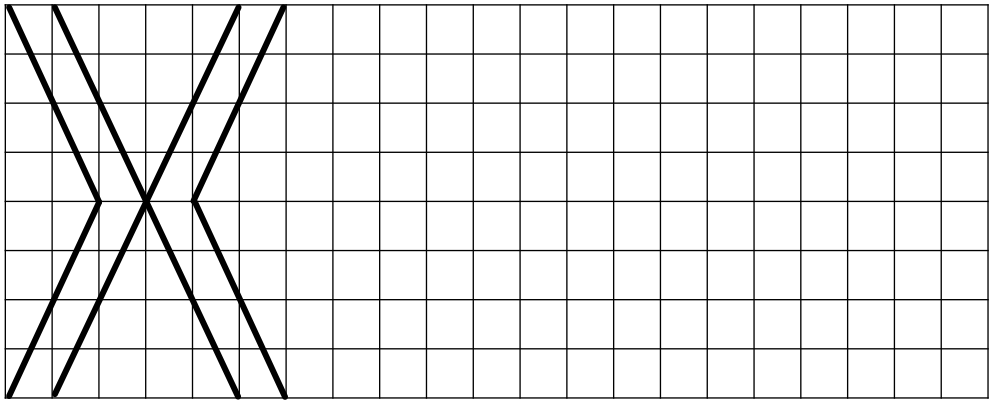

Continue la frise.

# Géométrie

CM1

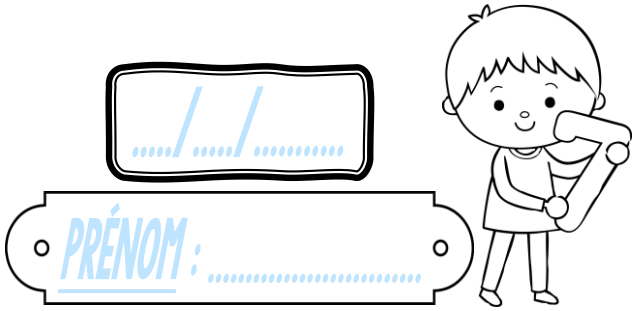


①

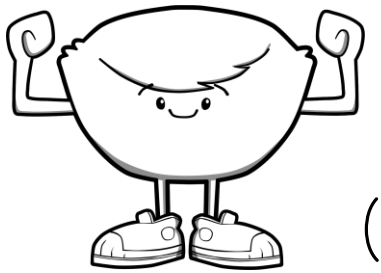

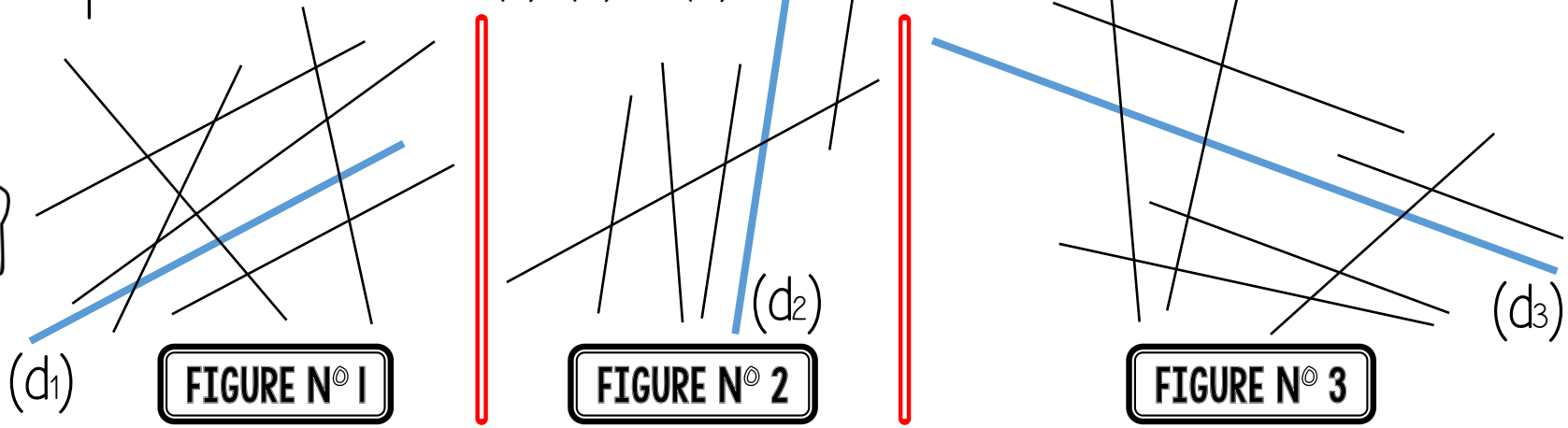

Repasse les droites parallèles aux droites (d1), (d2) et (d3).

②

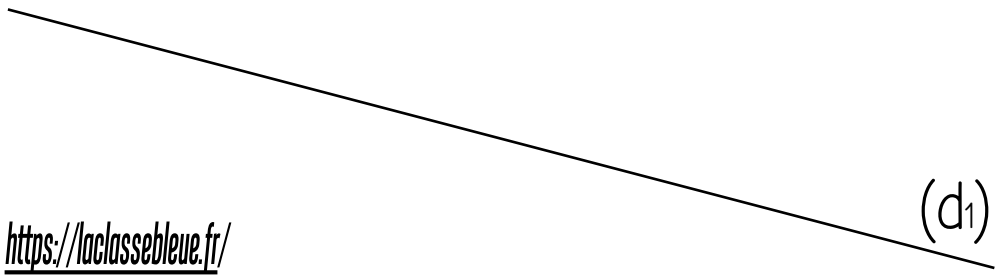

Trace une droite (d2) parallèle à (d1) et distante de 3 cm.

③

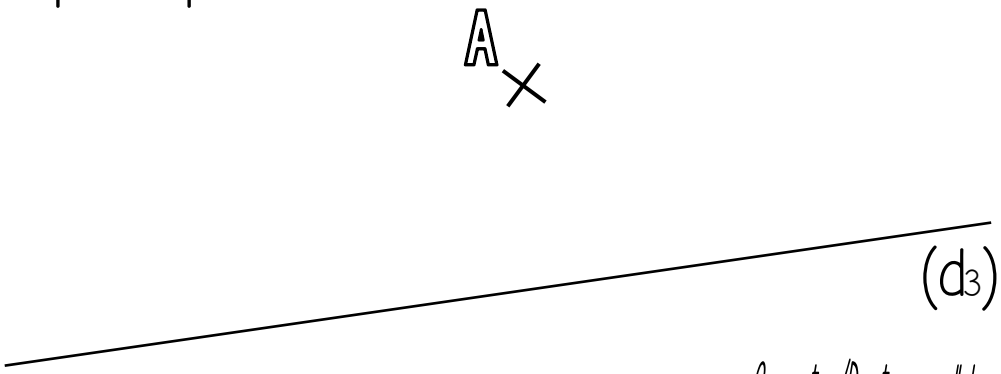

Trace une droite (d4) parallèle à (d3) et passant par le point A.