CM2-GÉOM

Je fais le point

Nom _____ Prénom _____ Date __/__/____

https://laclasseblue.fr/

Les axes de symétrie

Exercice n° 1

La droite en pointillé est-elle un axe de symétrie de la figure ?

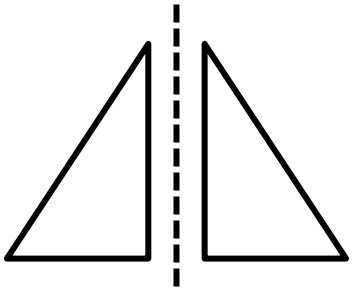

Oui Non

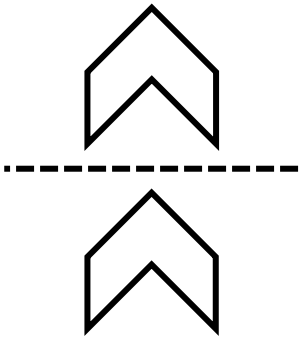

Oui Non

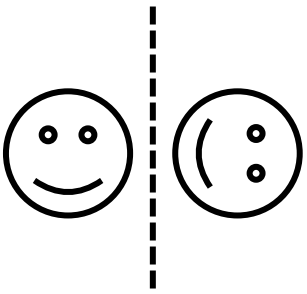

Oui Non

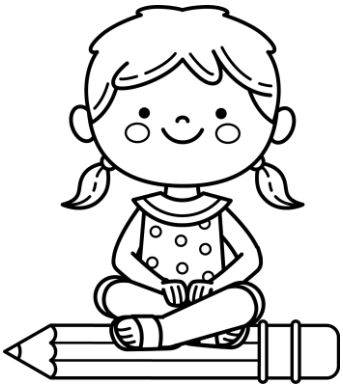

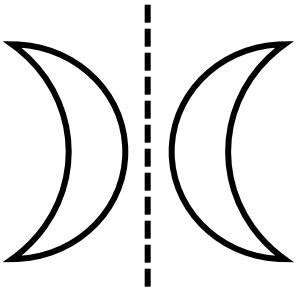

Oui Non

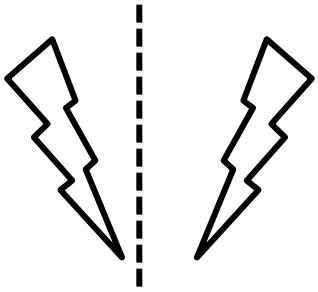

Oui Non

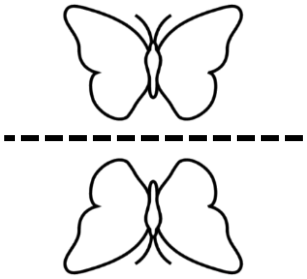

Oui Non

Évaluation

Identifier si une droite est axe de symétrie d'une figure.

/ 6

Exercice n° 2

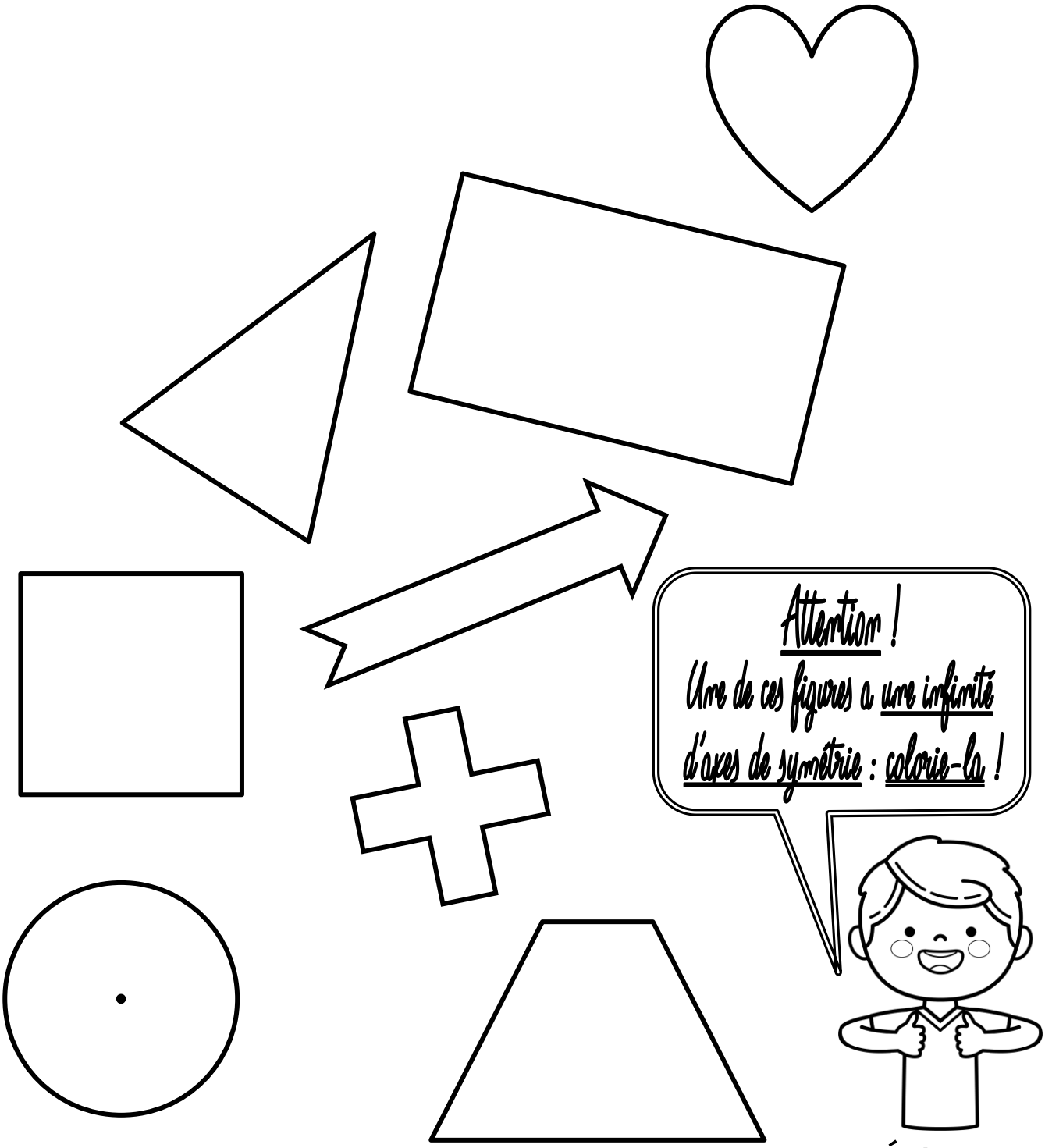

Trace le(s) axe(s) de symétrie de ces figures.

Évaluation

Tracer les axes de symétrie d'une figure.

/ 16